


Weight measurement with scales

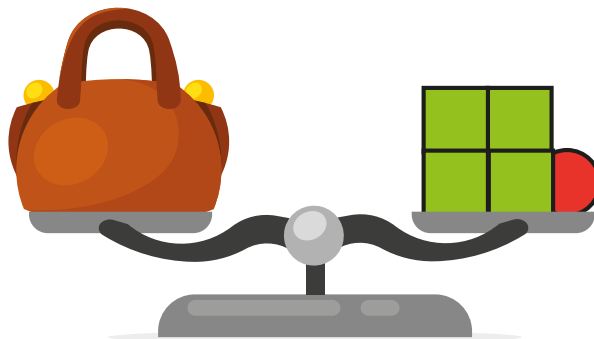
Name: _____

➤ Calculate the weight of each object on the scales by adding the weights of each figure. Write your answer in the box

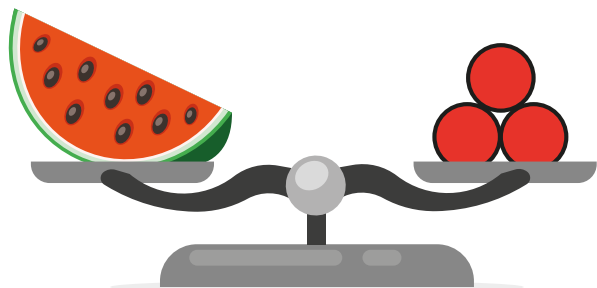
● 0.5 kg. ★ 2 kg. ■ 3 kg.




Weight kg.




Weight kg.



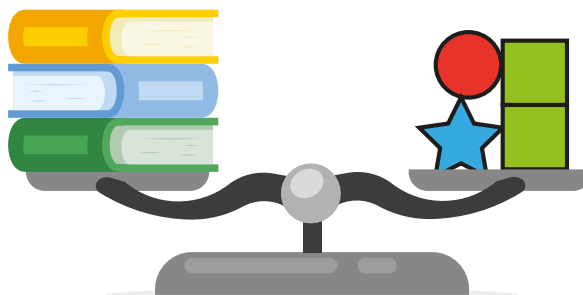
Weight kg.



Weight kg.



Weight kg.



Weight kg.


Weight measurement with scales

SKOOLGO

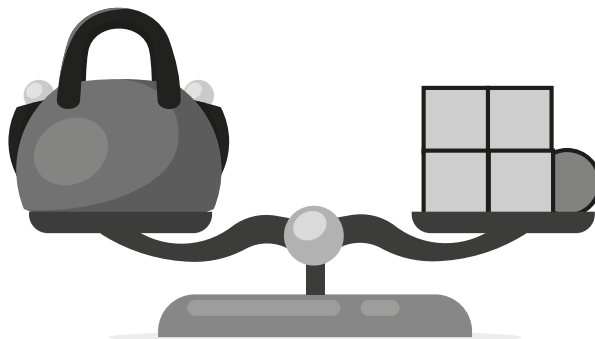
Name: _____

➤ Calculate the weight of each object on the scales by adding the weights of each figure. Write your answer in the box

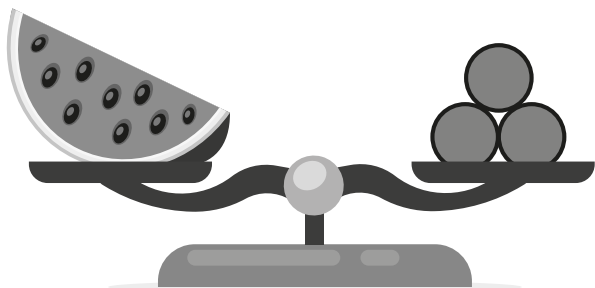
● 0.5 kg. ★ 2 kg. ■ 3 kg.




Weight kg.




Weight kg.



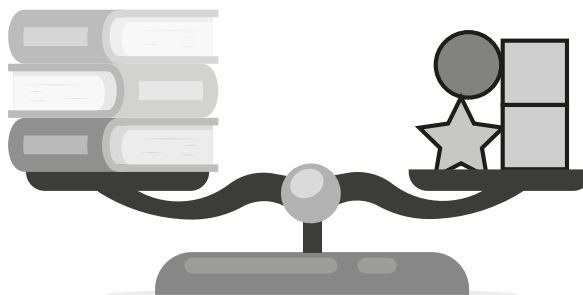
Weight kg.



Weight kg.



Weight kg.



Weight kg.